LO: Divide whole numbers using a written method.

Task

Work out the following.
Show your method!

1) 834 ÷ 3
2) 645 ÷ 5
3) 702 ÷ 6
4) 900 ÷ 4
5) 1000 ÷ 8

Challenge

Show how you could check that your answer is correct, using an appropriate method.

Master The Basics

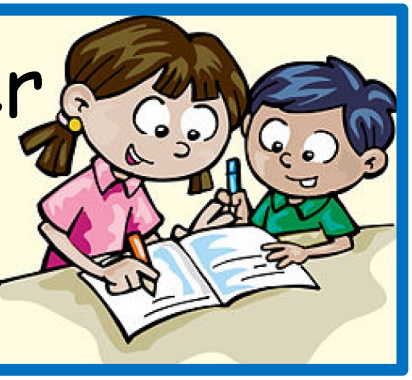

© NorledgeMaths

LO: Divide whole numbers using a written method.

Task

Work out the following.
Show your method!

1) 834 ÷ 3 **278**
2) 645 ÷ 5 **129**
3) 702 ÷ 6 **117**
4) 900 ÷ 4 **225**
5) 1000 ÷ 8 **125**

Challenge

Show how you could check that your answer is correct, using an appropriate method.

Answers

Master The Basics

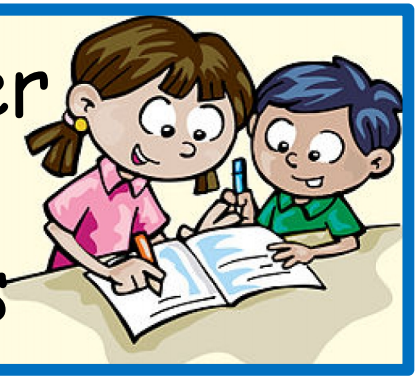

© NorledgeMaths